Cambridge International Examinations
Cambridge International General Certificate of Secondary Education

CANDIDATE NAME	

CENTER NUMBER							CANDIDATE NUMBER				

MATHEMATICS (US) **0444/13**

Paper 1 (Core) **October/November 2018**

1 hour

Candidates answer on the Question Paper.

Additional Materials: Geometrical instruments

READ THESE INSTRUCTIONS FIRST

Write your Center number, candidate number and name on all the work you hand in.
Write in dark blue or black pen.
You may use an HB pencil for any diagrams or graphs.
Do not use staples, paper clips, glue or correction fluid.
DO **NOT** WRITE IN ANY BARCODES.

Answer **all** questions.
CALCULATORS MUST NOT BE USED IN THIS PAPER.
All answers should be given in their simplest form.
If work is needed for any question it must be shown in the space provided.

The number of points is given in parentheses [ ] at the end of each question or part question.
The total of the points for this paper is 56.

This document consists of **11** printed pages and **1** blank page.

© UCLES 2018

Formula List

Area, A, of triangle, base b, height h.	$A = \frac{1}{2}bh$
Area, A, of circle, radius r.	$A = \pi r^2$
Circumference, C, of circle, radius r.	$C = 2\pi r$
Lateral surface area, A, of cylinder of radius r, height h.	$A = 2\pi rh$
Surface area, A, of sphere of radius r.	$A = 4\pi r^2$
Volume, V, of prism, cross-sectional area A, length l.	$V = Al$
Volume, V, of cylinder of radius r, height h.	$V = \pi r^2 h$
Volume, V, of sphere of radius r.	$V = \frac{4}{3}\pi r^3$

© UCLES 2018

1

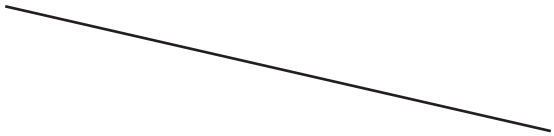

Measure the length of this line in centimeters.

..... cm [1]

2 Work out $\frac{5}{8}$ of 24 kg.

..... kg [1]

3 Work out \$3 as a percentage of \$60.

..... % [1]

4 Work out.

$$\frac{5.4-0.5}{7}$$

..... [1]

5 Factor.

$$y-2y^2$$

..... [1]

6 Jon wants to use a three-dimensional shape to model an apple.

Write down the mathematical name of the three-dimensional shape Jon should use.

..... [1]

7

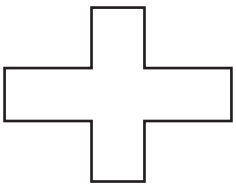

On the shape, draw all the lines of symmetry. [2]

8 Share \$72 in the ratio 5 : 4.

\$ ..... , \$ ..... [2]

9 **(a)** At noon on Wednesday, the temperature was 5 °C.
At midnight, the temperature was 8 °C lower.

Work out the temperature at midnight.

..... °C [1]

(b) At noon on Saturday, the temperature was 15 °C.
At midnight, the temperature was –3 °C.

Work out the difference in these temperatures.

..... °C [1]

10 Simplify.

$$2p - q - 3q - 5p$$

..... [2]

11 Write these numbers correct to 2 significant figures.

(a) 0.076 499

..... [1]

(b) 10 100

..... [1]

12 Work out $\frac{1}{4} \div \frac{2}{3}$.

Give your answer as a fraction.

..... [2]

13 **(a)** Write the number five million, two hundred, seven in figures.

..... [1]

(b) Write 0.008 13 in scientific notation.

..... [1]

14 Write down all the factors of 30.

..... [2]

15 Ethan has a box of toys.
He takes a toy at random.

Toy	Car	Train	Bus	Other
Probability	0.2	0.45		0.08

Complete the table. [2]

16 For the line $y = 4x - 6$, write down

(a) the slope,

..... [1]

(b) the y-intercept.

..... [1]

17

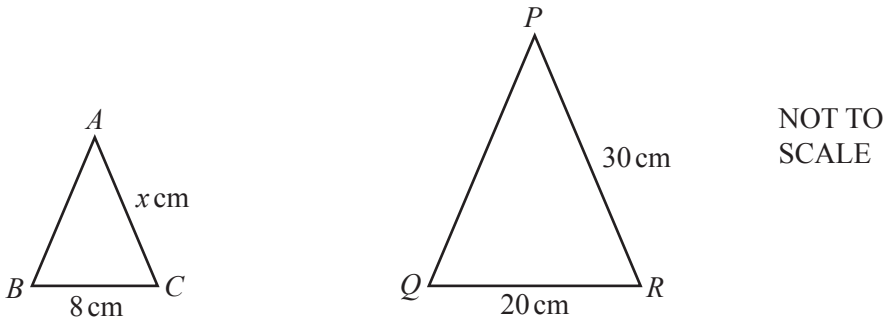

Triangle *ABC* is similar to triangle *PQR*.

Find the value of x.

$x =$ ..... [2]

18

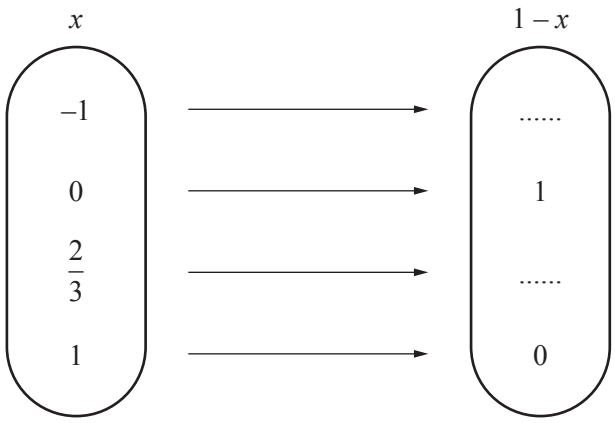

Complete the mapping diagram for the function $f(x) = 1 - x$.

[2]

19

16 7 23 18 73 20 95 17 89 54

For this list of numbers, find

(a) the median,

..... [2]

(b) the range.

..... [1]

20 **(a)**

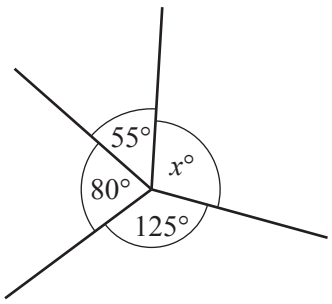

NOT TO SCALE

Find the value of x.

x = ... [1]

(b)

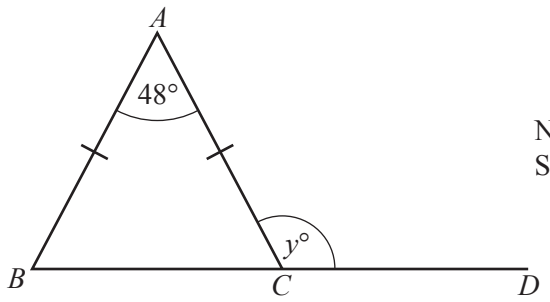

NOT TO SCALE

ABC is an isosceles triangle and BCD is a straight line.

Find the value of y.

y = ... [2]

21 Work out the size of an interior angle of a regular 20-sided polygon.

..... [3]

22 Solve.

(a) $3w - 7 = 32$

$w =$ ..... [2]

(b) $4(5x + 7) = 42$

$x =$ ..... [3]

23 A car travels at 120 km/h for 2 minutes.

Work out the distance the car travels.
Give your answer in meters.

..... m [3]

© UCLES 2018

24 Jo invests \$5000 at a rate of 1% per year compound interest.

Work out the value of her investment at the end of 2 years.

\$ ..... [3]

25

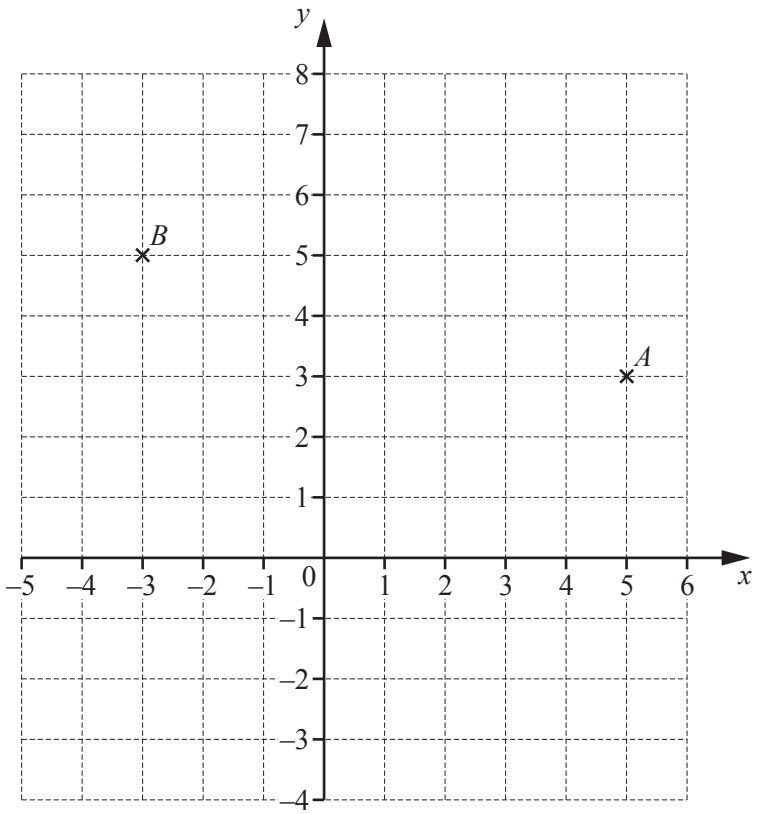

(a) Write down the co-ordinates of point A.

(..... , ...) [1]

(b) Plot the point C at (4, −3). [1]

(c) Find the vector $\overrightarrow{AB}$.

$\overrightarrow{AB} = \begin{pmatrix} \quad \\ \quad \end{pmatrix}$ [1]

26 **(a)** $g(x) = 3(x-1)$ for $1 \leqslant x \leqslant 6$.

(i) Dom thinks that it is possible to find the value of $g(7)$.

Is Dom correct?
Explain how you decide.

..... because .....

..... [1]

(ii)

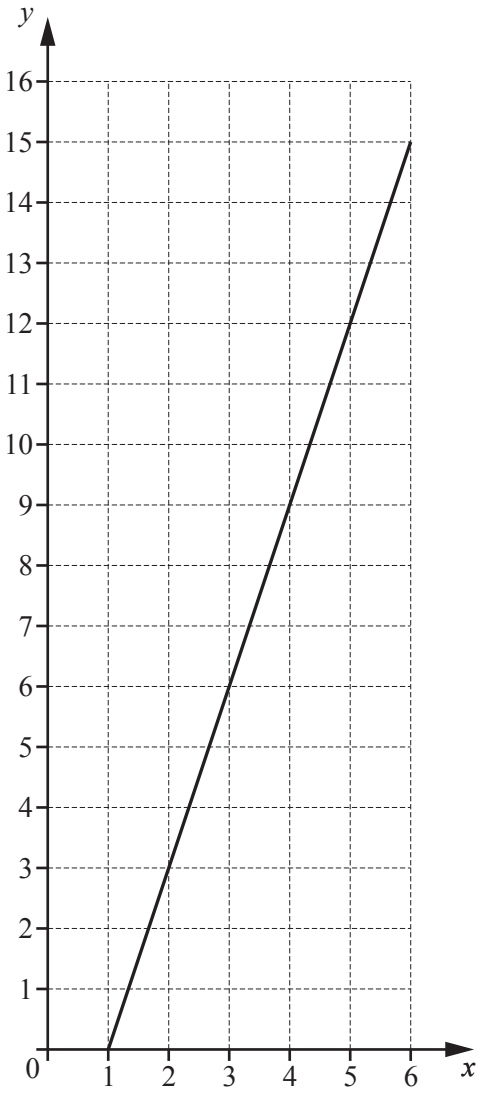

The diagram shows the graph of $y = g(x)$.

Write down the range of $g(x)$.

..... [1]

(b) Workers are given extra vacation days according to how many complete years they have worked at a factory.

The function

$$h(x) = 3(x - 1)$$

is used to work out the number of extra vacation days given to a worker who has worked for x complete years.

After 5 years, a worker does not receive any further extra vacation days.

Write down a suitable domain for $h(x)$.

..... [1]

BLANK PAGE

Permission to reproduce items where third-party owned material protected by copyright is included has been sought and cleared where possible. Every reasonable effort has been made by the publisher (UCLES) to trace copyright holders, but if any items requiring clearance have unwittingly been included, the publisher will be pleased to make amends at the earliest possible opportunity.

To avoid the issue of disclosure of answer-related information to candidates, all copyright acknowledgements are reproduced online in the Cambridge International Examinations Copyright Acknowledgements Booklet. This is produced for each series of examinations and is freely available to download at www.cie.org.uk after the live examination series.

Cambridge International Examinations is part of the Cambridge Assessment Group. Cambridge Assessment is the brand name of University of Cambridge Local Examinations Syndicate (UCLES), which is itself a department of the University of Cambridge.

© UCLES 2018