Cambridge Assessment International Education

Cambridge IGCSE™ (9–1)

CO-ORDINATED SCIENCES **0973/22**

Paper 2 Multiple Choice (Extended) **May/June 2020**

45 minutes

You must answer on the multiple choice answer sheet.

You will need: Multiple choice answer sheet
Soft clean eraser
Soft pencil (type B or HB is recommended)

INSTRUCTIONS

- There are **forty** questions on this paper. Answer **all** questions.
- For each question there are four possible answers **A**, **B**, **C** and **D**. Choose the **one** you consider correct and record your choice in soft pencil on the multiple choice answer sheet.
- Follow the instructions on the multiple choice answer sheet.
- Write in soft pencil.
- Write your name, centre number and candidate number on the multiple choice answer sheet in the spaces provided unless this has been done for you.
- Do **not** use correction fluid.
- Do **not** write on any bar codes.
- You may use a calculator.

INFORMATION

- The total mark for this paper is 40.
- Each correct answer will score one mark. A mark will not be deducted for a wrong answer.
- Any rough working should be done on this question paper.
- The Periodic Table is printed in the question paper.

This document has **16** pages. Blank pages are indicated.

IB20 06_0973_22/FP
© UCLES 2020

1 Which characteristic of living things is described as the removal of toxic materials and substances in excess of requirements?

A excretion

B homeostasis

C nutrition

D respiration

2 What is **not** in contact with cytoplasm?

A cellulose cell wall

B cell membrane

C chloroplast

D nucleus

3 A food contains reducing sugar, but no starch.

What colours will be obtained if samples of the food are tested with Benedict's solution and with iodine solution?

	Benedict's test	iodine test
A	blue	blue-black
B	blue	brown
C	red-orange	blue-black
D	red-orange	brown

4 Why do cells contain many different types of enzymes?

A Enzymes are affected by substrate concentration.

B Enzymes are affected by temperature.

C Enzymes have an active site complementary to a specific substrate.

D Enzymes work at different pH values.

5 In photosynthesis, how many molecules of glucose will be produced from twelve molecules of carbon dioxide?

A 2 **B** 6 **C** 12 **D** 24

© UCLES 2020

6 Why is calcium needed in the diet?

A to make carbohydrates

B to make teeth

C to make enzymes

D to make protein

7 Which is **not** a risk factor in coronary heart disease?

A diet high in fat

B low blood pressure

C smoking

D stress

8 Which cells produce mucus in the human breathing system?

A alveoli cells

B capillary cells

C ciliated cells

D goblet cells

9 What happens when the body temperature falls below normal?

A Arterioles supplying the skin constrict.

B Arterioles supplying the skin dilate.

C Capillaries move towards the skin surface.

D Capillaries move away from the skin surface.

10 Which statements about individuals in a large population of birds are correct?

1 All individuals are diploid.

2 Some individuals may have the same allele combination as both of their parents.

3 Some individuals will be better adapted to their environment than others.

A 1 and 2 only **B** 1 and 3 only **C** 2 and 3 only **D** 1, 2 and 3

11 A farmer wants to breed sheep that will produce a high yield of milk.

What is required for breeding these sheep?

	genetic variation	selective breeding	natural selection
A	✓	✓	✗
B	✓	✗	✓
C	✗	✓	✗
D	✗	✗	✓

key
✓ = yes
✗ = no

12

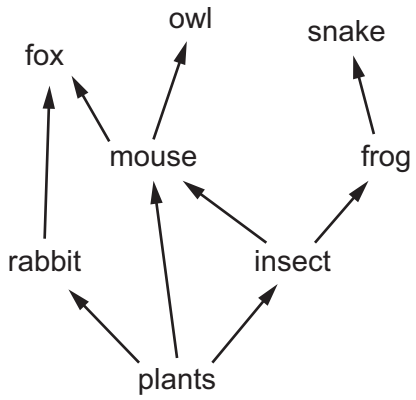

The diagram shows a food web.

Which statement is correct?

A The fox is a secondary consumer only.

B The mouse is a primary consumer only.

C The owl is a tertiary consumer only.

D The snake is a tertiary consumer only.

13

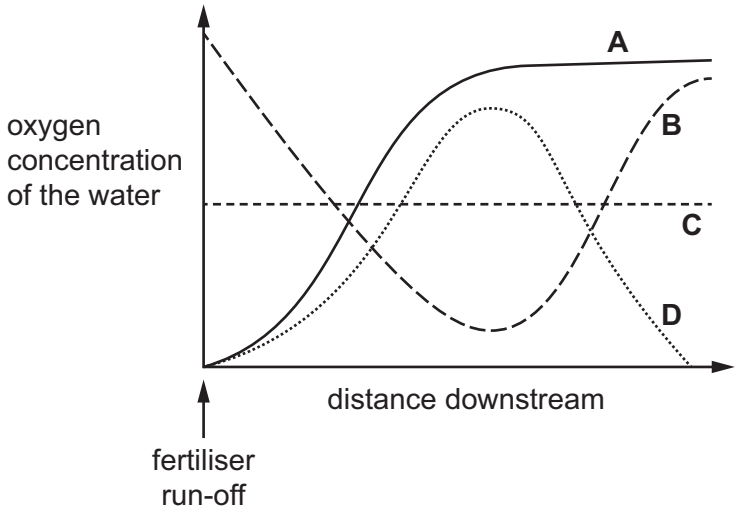

Which line shows how the oxygen concentration of the water changes after excess fertiliser has entered a stream?

14 Which statement about atoms and molecules is correct?

A All molecules are gases at room temperature and pressure.

B An atom is the smallest part of an element.

C Atoms of the same element all have the same mass.

D Molecules always contain atoms of more than one element.

15 What happens to rubidium atoms and to oxygen atoms when they form rubidium oxide, Rb_2O?

	rubidium atoms	oxygen atoms
A	gain one electron each	lose one electron each
B	gain one electron each	lose two electrons each
C	lose one electron each	gain one electron each
D	lose one electron each	gain two electrons each

16 Which dot-and-cross diagram represents the bonding in a molecule of carbon dioxide?

A

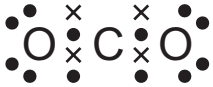

B

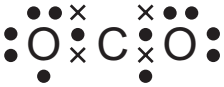

C

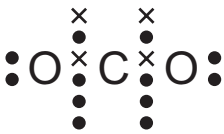

D

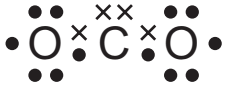

17

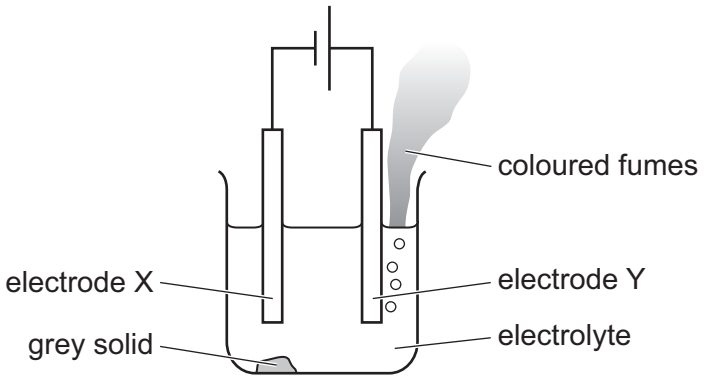

The diagram shows the electrolysis of lead(II) bromide using inert electrodes.

Which statement about this experiment is correct?

A Electrode X is positively charged.

B The coloured fumes are produced at the negative electrode.

C The electrolyte is lead(II) bromide.

D The grey solid is lead(II) bromide.

18 The ionic equation for the formation of chromium(III) ions is shown.

$$Cr \rightarrow Cr^{3+} + 3e^{-}$$

Which statement about chromium atoms is correct?

A They are oxidised by gaining electrons.

B They are oxidised by losing electrons.

C They are reduced by gaining electrons.

D They are reduced by losing electrons.

19 Aluminium oxide, Al_2O_3, nitrogen monoxide, NO, and sulfur trioxide, SO_3, are each tested with dilute hydrochloric acid and with aqueous sodium hydroxide.

The results are shown.

oxide	aqueous dilute hydrochloric acid	aqueous sodium hydroxide
Al_2O_3	✓	✓
NO	✗	✗
SO_3	✗	✓

key
✓ = reaction
✗ = no reaction

Which oxides are neutral oxides?

A Al_2O_3 and NO

B Al_2O_3 and SO_3

C NO only

D SO_3 only

20 Zinc oxide is an insoluble base.

It reacts with dilute hydrochloric acid to produce zinc chloride.

Zinc chloride is soluble in water.

Which statement about the preparation of zinc chloride crystals is correct?

A Once the reaction is complete there is no need to filter the reaction mixture.

B The reaction mixture is neutral at the point that no more zinc oxide reacts.

C Zinc chloride crystals are obtained by evaporation to dryness.

D Zinc chloride precipitates when the solution becomes neutral.

21 The properties of the elements in Group VII of the Periodic Table change going down the group.

Which change in properties is correct?

A They become darker in colour.

B They have lower atomic numbers.

C They have lower boiling points.

D They become more reactive.

22 Which metal is mixed with copper to make brass?

A aluminium

B iron

C magnesium

D zinc

23 Which statement is **not** a reason why aluminium is used in aircraft manufacture?

A It forms low density alloys.

B It is malleable.

C It is more reactive than iron.

D It is resistant to corrosion.

24 Which reaction does **not** take place in a catalytic converter?

A $2CO + O_2 \rightarrow 2CO_2$

B $2NO \rightarrow N_2 + O_2$

C $2NO + 2CO \rightarrow N_2 + 2CO_2$

D $2SO_2 + O_2 \rightarrow 2SO_3$

25 Which statement about calcium carbonate is **not** correct?

A It forms carbon dioxide when it is heated.

B It forms carbon dioxide when it is mixed with dilute hydrochloric acid.

C It is formed by heating lime.

D It neutralises acids.

© UCLES 2020

26

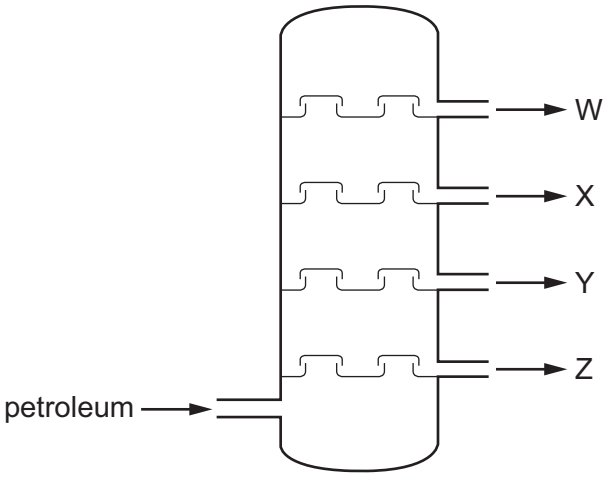

The diagram represents the fractional distillation of petroleum.

Four fractions, W, X, Y and Z, are produced.

Which statement about fraction Y is correct?

A The forces of attraction between molecules in Y are smaller than those in W.

B The molecules in Y are smaller than the molecules in Z.

C Y has a lower boiling point than X.

D Y vapourises more readily at room temperature than W and X, but less readily than Z.

27 Which row describes properties of alkenes?

	structure of molecules	products of complete combustion
A	contain only carbon and hydrogen	CO_2 and H_2O
B	contain only carbon and hydrogen	CO and H_2O
C	contain only single bonds	CO and H_2O
D	contain only single bonds	CO_2 and H_2O

28 A metal has a density of $20\,g/cm^3$.

A bar made of this metal has a volume of $50\,cm^3$.

What is the mass of the bar?

A 0.40 g **B** 2.5 g **C** 70 g **D** 1000 g

29 An object of mass m moving with speed v has kinetic energy E.

A second object, also of mass m, moves with speed $\frac{v}{2}$.

What is the kinetic energy of the second object?

A $\frac{E}{4}$ **B** $\frac{E}{2}$ **C** E **D** $2E$

30 Which energy resource does **not** have the Sun as its source of energy?

A coal

B geothermal

C hydroelectric

D waves

31

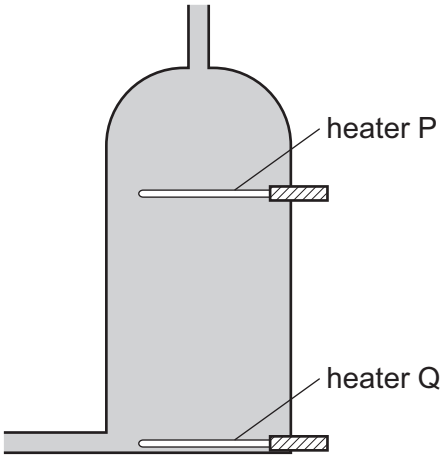

A hot water tank is fitted with two identical heaters P and Q. Heater P is fitted above heater Q as shown. The tank is full of cold water.

When only heater Q is switched on, it takes a long time to heat the tank of water to 60 °C.

What happens to the cold water when only heater P is switched on?

A All the water reaches 60 °C in less time.

B All the water reaches 60 °C in the same time.

C The water below heater P reaches 60 °C in less time.

D The water above heater P reaches 60 °C in less time.

32 ‘The maximum distance a particle on the surface of deep water moves from its rest position when a wave passes it.’

Which property of a wave does this describe?

A amplitude

B frequency

C speed

D wavelength

33

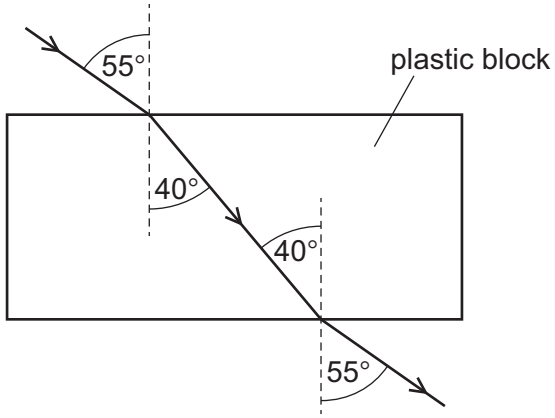

The diagram shows light passing through a plastic block.

What is the refractive index of the plastic?

A 0.73 **B** 0.78 **C** 1.27 **D** 1.38

34 Which ray diagram represents the formation of a virtual image I of an object O?

A

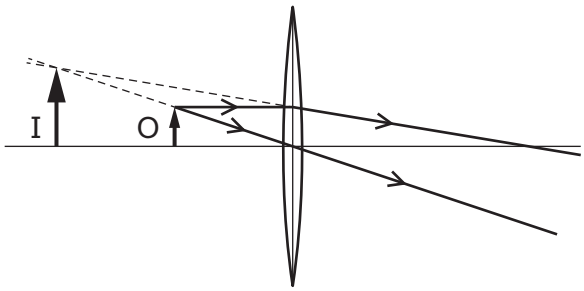

B

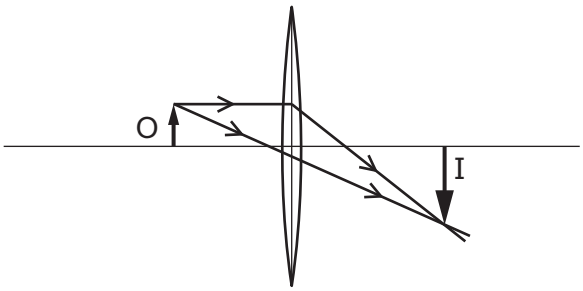

C

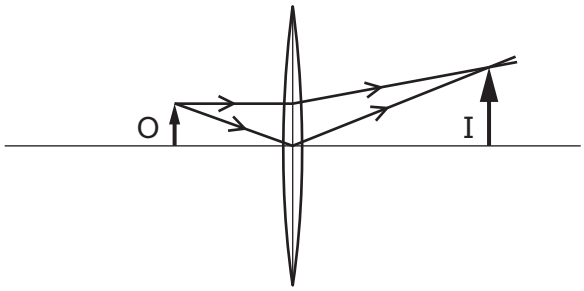

D

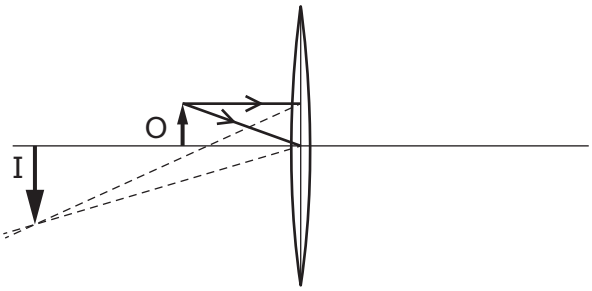

35

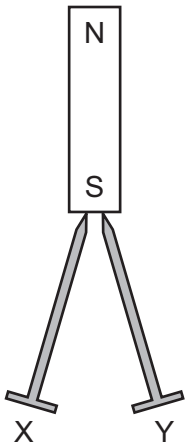

Two unmagnetised iron nails are in contact with the S-pole of a permanent magnet. The heads of the nails X and Y repel each other.

Why do X and Y repel?

A X becomes an N-pole and Y becomes an S-pole.

B X becomes an S-pole and Y becomes an N-pole.

C X and Y both become N-poles.

D X and Y both become S-poles.

36

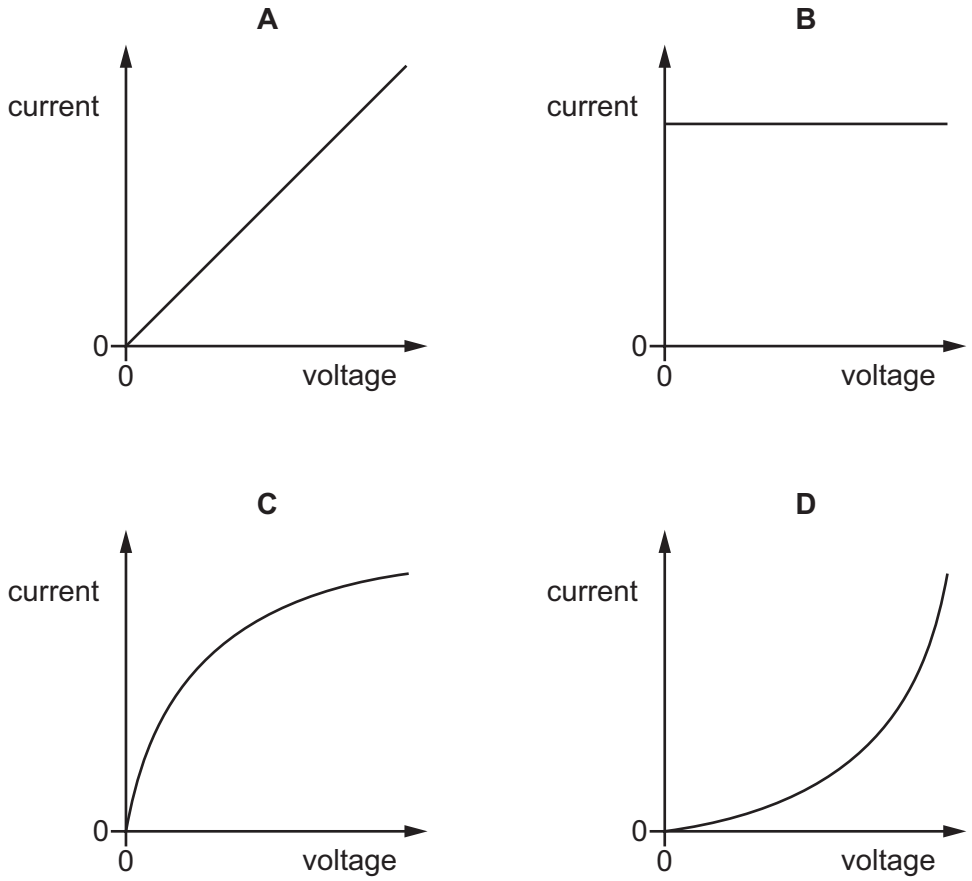

Which graph is the current–voltage characteristic of a filament lamp?

37 There is a current of 100 mA in a circuit.

How much charge flows through the circuit in 1.5 minutes?

A 0.15 C **B** 9.0 C **C** 150 C **D** 9000 C

38 A fuse is a safety device for use in an electrical circuit.

The current in the circuit becomes greater than the rated value for the fuse.

What happens?

A The current decreases to zero.

B The current decreases to the rated value for the fuse.

C The thickness of the insulation around the wires increases.

D The current is sent to the outer case of the appliance.

39 What is the purpose of the slip rings in an alternating current (a.c.) generator?

A to allow each end of the coil to contact each carbon brush alternately

B to allow each end of the coil to remain in contact with the same carbon brush at all times

C to maintain a constant voltage in the output circuit while the coil is rotating

D to remain stationary while the coil rotates between them

40

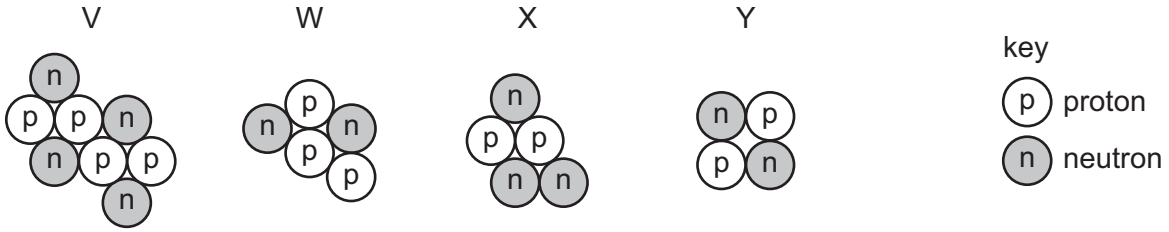

The diagrams represent the nuclei of four different atoms V, W, X and Y.

Which two diagrams represent isotopes of the same element?

A V and Y **B** W and X **C** X and Y **D** Y and W

BLANK PAGE

Permission to reproduce items where third-party owned material protected by copyright is included has been sought and cleared where possible. Every reasonable effort has been made by the publisher (UCLES) to trace copyright holders, but if any items requiring clearance have unwittingly been included, the publisher will be pleased to make amends at the earliest possible opportunity.

To avoid the issue of disclosure of answer-related information to candidates, all copyright acknowledgements are reproduced online in the Cambridge Assessment International Education Copyright Acknowledgements Booklet. This is produced for each series of examinations and is freely available to download at www.cambridgeinternational.org after the live examination series.

Cambridge Assessment International Education is part of the Cambridge Assessment Group. Cambridge Assessment is the brand name of the University of Cambridge Local Examinations Syndicate (UCLES), which itself is a department of the University of Cambridge.

© UCLES 2020

The Periodic Table of Elements

Key

atomic number
atomic symbol
name
relative atomic mass

Group I	Group II											Group III	Group IV	Group V	Group VI	Group VII	Group VIII
							1 **H** hydrogen 1										2 **He** helium 4
3 **Li** lithium 7	4 **Be** beryllium 9											5 **B** boron 11	6 **C** carbon 12	7 **N** nitrogen 14	8 **O** oxygen 16	9 **F** fluorine 19	10 **Ne** neon 20
11 **Na** sodium 23	12 **Mg** magnesium 24											13 **Al** aluminium 27	14 **Si** silicon 28	15 **P** phosphorus 31	16 **S** sulfur 32	17 **Cl** chlorine 35.5	18 **Ar** argon 40
19 **K** potassium 39	20 **Ca** calcium 40	21 **Sc** scandium 45	22 **Ti** titanium 48	23 **V** vanadium 51	24 **Cr** chromium 52	25 **Mn** manganese 55	26 **Fe** iron 56	27 **Co** cobalt 59	28 **Ni** nickel 59	29 **Cu** copper 64	30 **Zn** zinc 65	31 **Ga** gallium 70	32 **Ge** germanium 73	33 **As** arsenic 75	34 **Se** selenium 79	35 **Br** bromine 80	36 **Kr** krypton 84
37 **Rb** rubidium 85	38 **Sr** strontium 88	39 **Y** yttrium 89	40 **Zr** zirconium 91	41 **Nb** niobium 93	42 **Mo** molybdenum 96	43 **Tc** technetium –	44 **Ru** ruthenium 101	45 **Rh** rhodium 103	46 **Pd** palladium 106	47 **Ag** silver 108	48 **Cd** cadmium 112	49 **In** indium 115	50 **Sn** tin 119	51 **Sb** antimony 122	52 **Te** tellurium 128	53 **I** iodine 127	54 **Xe** xenon 131
55 **Cs** caesium 133	56 **Ba** barium 137	57–71 lanthanoids	72 **Hf** hafnium 178	73 **Ta** tantalum 181	74 **W** tungsten 184	75 **Re** rhenium 186	76 **Os** osmium 190	77 **Ir** iridium 192	78 **Pt** platinum 195	79 **Au** gold 197	80 **Hg** mercury 201	81 **Tl** thallium 204	82 **Pb** lead 207	83 **Bi** bismuth 209	84 **Po** polonium –	85 **At** astatine –	86 **Rn** radon –
87 **Fr** francium –	88 **Ra** radium –	89–103 actinoids	104 **Rf** rutherfordium –	105 **Db** dubnium –	106 **Sg** seaborgium –	107 **Bh** bohrium –	108 **Hs** hassium –	109 **Mt** meitnerium –	110 **Ds** darmstadtium –	111 **Rg** roentgenium –	112 **Cn** copernicium –		114 **Fl** flerovium –		116 **Lv** livermorium –		

lanthanoids	57 **La** lanthanum 139	58 **Ce** cerium 140	59 **Pr** praseodymium 141	60 **Nd** neodymium 144	61 **Pm** promethium –	62 **Sm** samarium 150	63 **Eu** europium 152	64 **Gd** gadolinium 157	65 **Tb** terbium 159	66 **Dy** dysprosium 163	67 **Ho** holmium 165	68 **Er** erbium 167	69 **Tm** thulium 169	70 **Yb** ytterbium 173	71 **Lu** lutetium 175
actinoids	89 **Ac** actinium –	90 **Th** thorium 232	91 **Pa** protactinium 231	92 **U** uranium 238	93 **Np** neptunium –	94 **Pu** plutonium –	95 **Am** americium –	96 **Cm** curium –	97 **Bk** berkelium –	98 **Cf** californium –	99 **Es** einsteinium –	100 **Fm** fermium –	101 **Md** mendelevium –	102 **No** nobelium –	103 **Lr** lawrencium –

The volume of one mole of any gas is 24 dm^3 at room temperature and pressure (r.t.p.).

© UCLES 2020