Cambridge Assessment International Education

# Cambridge IGCSE™

**COMBINED SCIENCE** **0653/21**

Paper 2 Multiple Choice (Extended) **October/November 2021**

**45 minutes**

You must answer on the multiple choice answer sheet.

You will need: Multiple choice answer sheet
Soft clean eraser
Soft pencil (type B or HB is recommended)

**INSTRUCTIONS**

- There are **forty** questions on this paper. Answer **all** questions.
- For each question there are four possible answers **A**, **B**, **C** and **D**. Choose the **one** you consider correct and record your choice in soft pencil on the multiple choice answer sheet.
- Follow the instructions on the multiple choice answer sheet.
- Write in soft pencil.
- Write your name, centre number and candidate number on the multiple choice answer sheet in the spaces provided unless this has been done for you.
- Do **not** use correction fluid.
- Do **not** write on any bar codes.
- You may use a calculator.

**INFORMATION**

- The total mark for this paper is 40.
- Each correct answer will score one mark.
- Any rough working should be done on this question paper.
- The Periodic Table is printed in the question paper.

This document has **16** pages. Any blank pages are indicated.

IB21 11_0653_21/3RP
© UCLES 2021

**1** Movement is a characteristic of all living organisms.

Which two other characteristics of living organisms provide the energy for movement?

**A** excretion and nutrition

**B** growth and sensitivity

**C** nutrition and respiration

**D** respiration and growth

**2** What are all living organisms made of?

**A** cells

**B** chloroplasts

**C** muscles

**D** organs

**3** Which statement about enzymes is correct?

**A** They are denatured at high temperatures.

**B** They all have an optimum pH of 7.

**C** They all have an optimum temperature of 10 °C.

**D** They are made of carbohydrates.

**4** Which letters from the list represent the balanced equation for photosynthesis?

| | | | |
|---|---|---|---|
| P | $C_6H_{12}O_6$ | T | $H_2O$ |
| Q | $6C_6H_{12}O_6$ | U | $6H_2O$ |
| R | $CO_2$ | V | $O_2$ |
| S | $6CO_2$ | W | $6O_2$ |

**A** P + U → R + V

**B** Q + T → S + U

**C** R + T → W + P

**D** U + S → P + W

**5** What is an effect of iron deficiency in the diet?

**A** anaemia

**B** constipation

**C** coronary heart disease

**D** scurvy

**6** The following paragraph is a description of the digestion of fats.

Large pieces of fat are broken down into smaller pieces of fat by ……1…… digestion. These smaller pieces of fat can then be broken down by the enzyme ……2…… . This is ……3…… digestion. During this process, the larger molecules are broken down into smaller, ……4…… molecules.

Which row correctly completes gaps 1, 2, 3 and 4?

| | 1 | 2 | 3 | 4 |
|---|---|---|---|---|
| **A** | chemical | lipase | mechanical | soluble |
| **B** | chemical | protease | mechanical | insoluble |
| **C** | mechanical | lipase | chemical | soluble |
| **D** | mechanical | protease | chemical | insoluble |

**7** Which row correctly describes double circulation in mammals?

| | pressure of blood from heart to body | pressure of blood from heart to lungs | type of blood from heart to lungs |
|---|---|---|---|
| **A** | high | high | oxygenated |
| **B** | high | low | deoxygenated |
| **C** | low | high | deoxygenated |
| **D** | low | low | oxygenated |

**8**

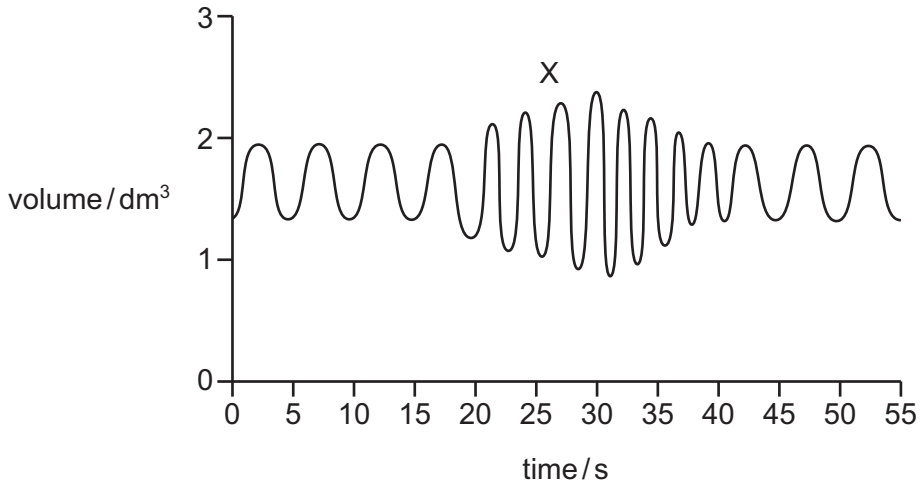

What causes the change in breathing seen at X?

**A** decreased oxygen in the blood

**B** decreased lactic acid in the blood

**C** increased carbon dioxide in the blood

**D** increased sweating

**9** A plant shoot is illuminated from one side only.

What collects on the shaded side of the plant shoot?

**A** auxin

**B** chlorophyll

**C** glucose

**D** starch

**10** Which part of a flower is **not** required for pollination?

**A** anther

**B** sepal

**C** stamen

**D** stigma

**11**

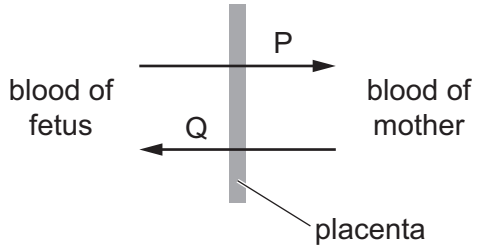

The diagram represents the human placenta.

P and Q show the net movement of substances.

Which row identifies substances that travel in the directions of P and Q?

| | in direction P | in direction Q |
|---|---|---|
| **A** | blood | urea |
| **B** | oxygen | carbon dioxide |
| **C** | excretory products | glucose |
| **D** | amino acids | toxins |

**12** The diagram represents four organisms in a food chain.

$$T \rightarrow U \rightarrow V \rightarrow W$$

Which organisms are consumers?

**A** T, U and V **B** T, U and W **C** T, V and W **D** U, V and W

**13** Carbon dioxide levels in the atmosphere have risen by 30% in the last 60 years.

Which actions have contributed to this increase?

1 burning fossil fuels

2 deforestation

3 extinction of species

**A** 1 only **B** 1 and 2 only **C** 2 and 3 only **D** 1, 2 and 3

**14** Which statement describes the change when water becomes ice at 0 °C?

**A** The particles collide with each other more frequently.

**B** The particles have more kinetic energy.

**C** The process is endothermic.

**D** The process is exothermic.

**15** Which statement explains why ionic compounds have higher melting points than covalent compounds?

**A** Attractive forces are stronger between ions than between molecules.

**B** Ionic bonds are stronger than covalent bonds.

**C** Ions are formed by the transfer of electrons from one atom to another.

**D** The atoms in covalent molecules share electrons.

**16** Aluminium sulfate is made when aluminium hydroxide, $Al(OH)_3$, reacts with dilute sulfuric acid, $H_2SO_4$.

What is the formula of aluminium sulfate?

**A** $AlSO_4$ **B** $Al_2SO_4$ **C** $Al_2(SO_4)_3$ **D** $Al_3(SO_4)_2$

**17** Hydrogen peroxide decomposes to form water and oxygen.

Which changes in temperature and in concentration **both** reduce the rate of this reaction?

| | temperature of hydrogen peroxide | concentration of hydrogen peroxide |
|---|---|---|
| **A** | decrease | decrease |
| **B** | decrease | increase |
| **C** | increase | decrease |
| **D** | increase | increase |

**18** Magnesium reacts with copper oxide.

The equation for this reaction is shown.

$$Mg + CuO \rightarrow MgO + Cu$$

Which substance is acting as an oxidising agent in this reaction?

**A** Cu **B** CuO **C** Mg **D** MgO

**19** Which word equation correctly describes a reaction of dilute sulfuric acid?

**A** sulfuric acid + zinc → zinc sulfate + water

**B** sulfuric acid + zinc carbonate → zinc sulfate + carbon dioxide

**C** sulfuric acid + zinc hydroxide → zinc sulfate + water

**D** sulfuric acid + zinc oxide → zinc sulfate + hydrogen

© UCLES 2021

**20** A piece of damp blue litmus paper is placed in a gas.

The litmus paper turns red and then turns white.

What is the gas?

**A** carbon dioxide

**B** chlorine

**C** hydrogen

**D** oxygen

**21** Elements in Group I and Group VII of the Periodic Table are listed.

| Group I | Group VII |
|---|---|
| Li | F |
| Na | C*l* |
| K | Br |
| Rb | I |

Group I elements react with Group VII elements.

Which compound is formed most vigorously?

**A** LiF **B** LiI **C** RbF **D** RbI

**22** Which part of the Periodic Table contains elements that are used as catalysts?

**A** Group I

**B** Group VII

**C** noble gases

**D** transition metals

**23** Brass is an alloy.

What is brass?

**A** a compound containing two metallic elements

**B** a compound containing two non-metallic elements

**C** a mixture containing two metallic elements

**D** a mixture containing two non-metallic elements

**24** Four metals E, F, G and H are mixed with solutions of metal salts.

The results are shown.

| metal | metal salt | result |
|---|---|---|
| H | E chloride | no reaction |
| E | F chloride | reacts |
| E | G chloride | reacts |
| F | H chloride | no reaction |
| G | H chloride | reacts |

What is the order of reactivity of these metals, from most to least reactive?

**A** E → H → G → F

**B** E → G → H → F

**C** F → H → G → E

**D** F → G → H → E

**25** Carbon is used in the production of iron in a blast furnace.

A student suggests four reasons why carbon is added to the blast furnace.

1 It is an oxidising agent.

2 It burns to produce high temperatures.

3 It removes impurities by forming slag.

4 It reacts with carbon dioxide to form carbon monoxide.

Which reasons are correct?

**A** 1 and 2 **B** 1 and 4 **C** 2 and 3 **D** 2 and 4

**26**

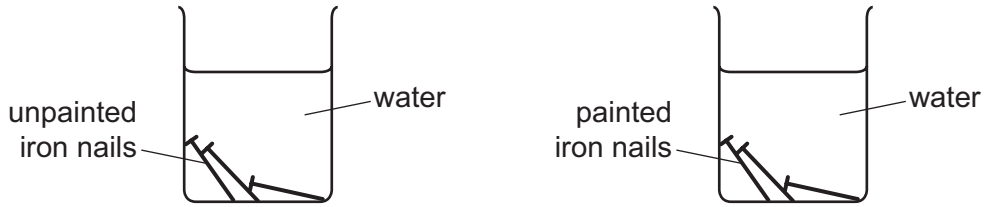

A student measures the masses of three unpainted and three painted iron nails.

The student places the nails into separate beakers of water.

After one week, the student removes the nails from the beakers, dries them and measures the masses again.

Which row about the masses of the iron nails is correct?

| | mass of unpainted iron nails | mass of painted iron nails |
|---|---|---|
| **A** | decreased | decreased |
| **B** | decreased | unchanged |
| **C** | increased | increased |
| **D** | increased | unchanged |

**27**

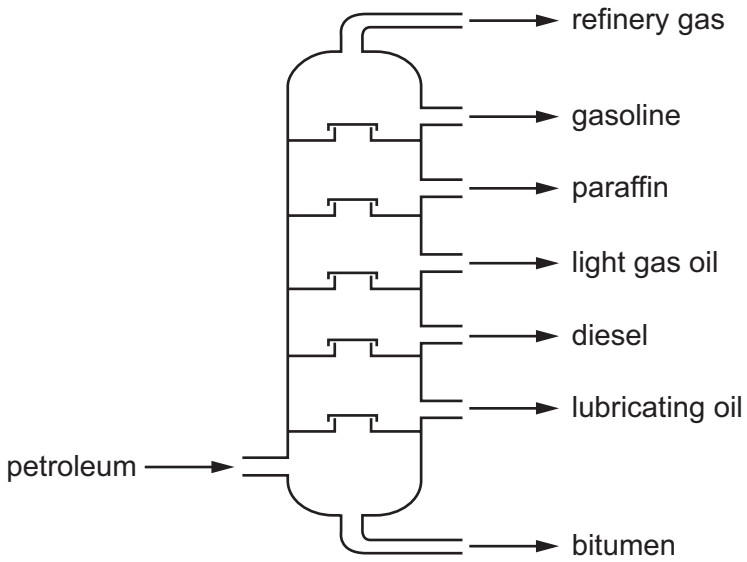

The fractional distillation of petroleum is shown.

Which fraction contains molecules that have the largest attractive forces?

**A** bitumen

**B** diesel

**C** gasoline

**D** refinery gas

**28**

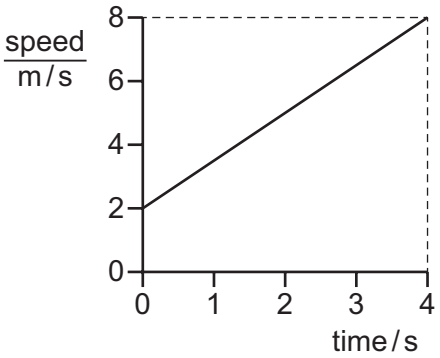

The diagram shows the speed–time graph for an object that is accelerating.

What is the acceleration of the object and what is the distance it travels in 4.0 s?

| | acceleration / $m/s^2$ | distance / m |
|---|---|---|
| **A** | 1.5 | 20 |
| **B** | 1.5 | 32 |
| **C** | 2.0 | 20 |
| **D** | 2.0 | 32 |

**29** A ball of mass *m* is thrown vertically upwards with an initial speed *v*.

The gravitational field strength is *g*.

What is the kinetic energy of the ball when it has risen through a height *h* above its starting point?

**A** $\frac{1}{2}(mv)^2 + mgh$

**B** $\frac{1}{2}(mv)^2 - mgh$

**C** $\frac{1}{2}mv^2 + mgh$

**D** $\frac{1}{2}mv^2 - mgh$

**30** A gas loses energy and changes state to become a liquid.

How do the forces between the molecules and the distances between the molecules change?

| | forces between molecules | distances between molecules |
|---|---|---|
| **A** | decrease | decrease |
| **B** | decrease | increase |
| **C** | increase | decrease |
| **D** | increase | increase |

**31**

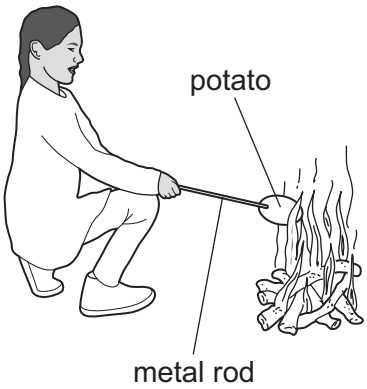

A student cooks a potato in a fire. The student holds the potato using a metal rod.

Which transfer of thermal energy is caused mainly by radiation?

**A** from the fire to the air above the fire

**B** from the fire to the student's face

**C** from the inside of the potato to the student's hand

**D** from the outside of the potato to the inside of the potato

**32** A microwave oven uses microwaves with a frequency of $2.5 \times 10^9$ Hz.

What is the wavelength of these microwaves?

**A** 0.0075 m **B** 0.12 m **C** 7.5 m **D** 12 m

**33**

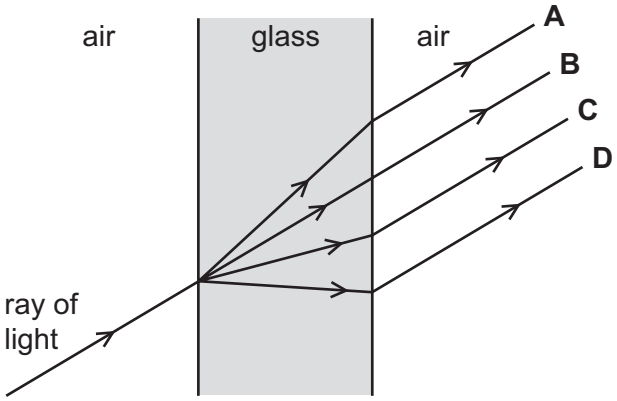

A ray of light passes through a glass window.

Which path does it take?

**34**

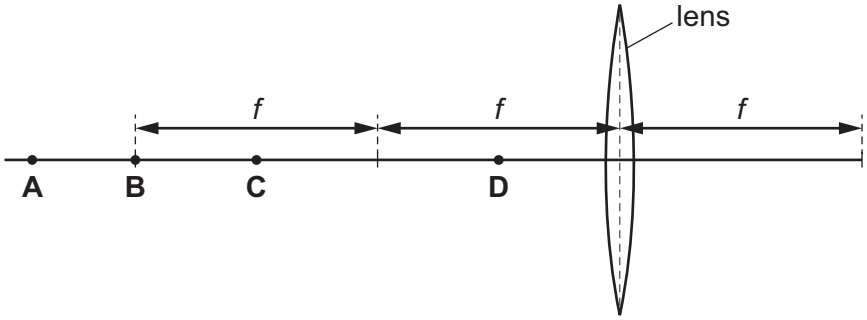

The diagram shows a thin converging lens with focal length *f*.

The lens forms a magnified, upright image of an object.

At which point is the object placed?

**35** Sound travels at different speeds in air, glass and water.

Which list shows these three materials in the order of increasing speed of sound (slowest to fastest)?

**A** air → water → glass

**B** glass → water → air

**C** water → air → glass

**D** water → glass → air

**36** There is a current of 4.0 A in a resistor.

How much charge passes through the resistor in 8.0 s?

**A** 0.50 C **B** 2.0 C **C** 12 C **D** 32 C

**37**

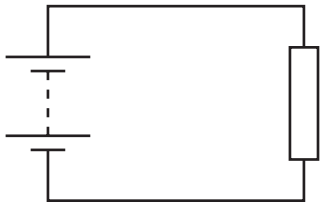

A circuit contains a battery connected to a resistor.

Which values of electromotive force (e.m.f.) and resistance produce the smallest current in the circuit?

| | e.m.f. / V | resistance / Ω |
|---|---|---|
| **A** | 6.0 | 10 |
| **B** | 6.0 | 20 |
| **C** | 24 | 80 |
| **D** | 24 | 160 |

**38** Four wires are made from the same material but have different lengths and diameters.

Which wire has the smallest resistance?

| | length / cm | diameter / mm |
|---|---|---|
| **A** | 50 | 0.10 |
| **B** | 50 | 0.20 |
| **C** | 100 | 0.10 |
| **D** | 100 | 0.20 |

**39**

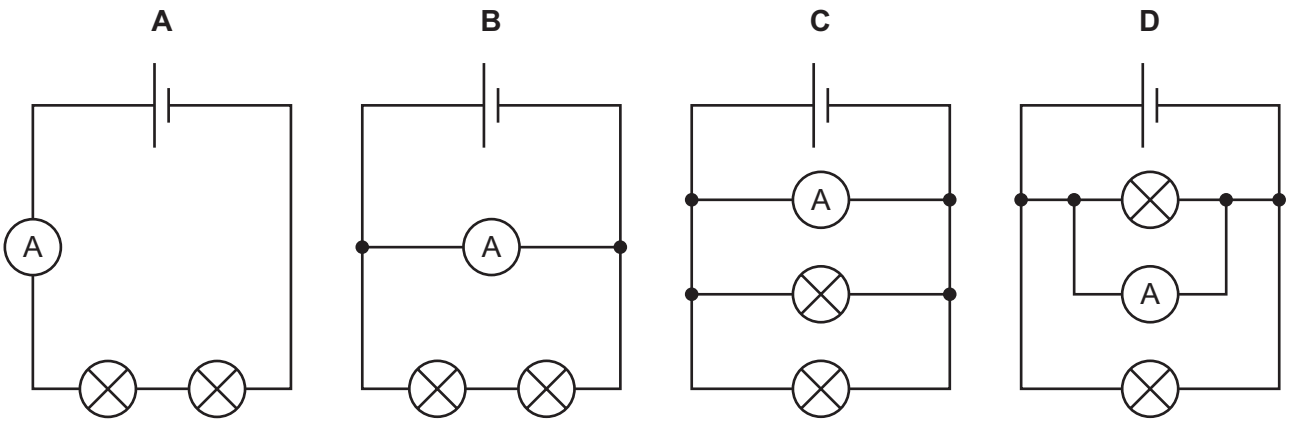

The diagrams show four circuits, each containing an ammeter and two lamps with different resistances.

Which circuit shows an ammeter with a reading equal to the current in each lamp?

**40** What is the purpose of a fuse in an electric circuit?

**A** It acts as an extra resistor in the circuit.

**B** It keeps the current at a steady value.

**C** It keeps the voltage at a steady value.

**D** It protects the circuit from a current that is too large.

**BLANK PAGE**

Permission to reproduce items where third-party owned material protected by copyright is included has been sought and cleared where possible. Every reasonable effort has been made by the publisher (UCLES) to trace copyright holders, but if any items requiring clearance have unwittingly been included, the publisher will be pleased to make amends at the earliest possible opportunity.

To avoid the issue of disclosure of answer-related information to candidates, all copyright acknowledgements are reproduced online in the Cambridge Assessment International Education Copyright Acknowledgements Booklet. This is produced for each series of examinations and is freely available to download at www.cambridgeinternational.org after the live examination series.

Cambridge Assessment International Education is part of the Cambridge Assessment Group. Cambridge Assessment is the brand name of the University of Cambridge Local Examinations Syndicate (UCLES), which itself is a department of the University of Cambridge.

© UCLES 2021 

## The Periodic Table of Elements

**Key**

| atomic number |
|---|
| **atomic symbol** |
| name |
| relative atomic mass |

| Group | I | II | | | | | | | | | | | III | IV | V | VI | VII | VIII |
|---|---|---|---|---|---|---|---|---|---|---|---|---|---|---|---|---|---|---|
| | | | | | | | 1<br>H<br>hydrogen<br>1 | | | | | | | | | | | 2<br>He<br>helium<br>4 |
| | 3<br>Li<br>lithium<br>7 | 4<br>Be<br>beryllium<br>9 | | | | | | | | | | | 5<br>B<br>boron<br>11 | 6<br>C<br>carbon<br>12 | 7<br>N<br>nitrogen<br>14 | 8<br>O<br>oxygen<br>16 | 9<br>F<br>fluorine<br>19 | 10<br>Ne<br>neon<br>20 |
| | 11<br>Na<br>sodium<br>23 | 12<br>Mg<br>magnesium<br>24 | | | | | | | | | | | 13<br>Al<br>aluminium<br>27 | 14<br>Si<br>silicon<br>28 | 15<br>P<br>phosphorus<br>31 | 16<br>S<br>sulfur<br>32 | 17<br>Cl<br>chlorine<br>35.5 | 18<br>Ar<br>argon<br>40 |
| | 19<br>K<br>potassium<br>39 | 20<br>Ca<br>calcium<br>40 | 21<br>Sc<br>scandium<br>45 | 22<br>Ti<br>titanium<br>48 | 23<br>V<br>vanadium<br>51 | 24<br>Cr<br>chromium<br>52 | 25<br>Mn<br>manganese<br>55 | 26<br>Fe<br>iron<br>56 | 27<br>Co<br>cobalt<br>59 | 28<br>Ni<br>nickel<br>59 | 29<br>Cu<br>copper<br>64 | 30<br>Zn<br>zinc<br>65 | 31<br>Ga<br>gallium<br>70 | 32<br>Ge<br>germanium<br>73 | 33<br>As<br>arsenic<br>75 | 34<br>Se<br>selenium<br>79 | 35<br>Br<br>bromine<br>80 | 36<br>Kr<br>krypton<br>84 |
| | 37<br>Rb<br>rubidium<br>85 | 38<br>Sr<br>strontium<br>88 | 39<br>Y<br>yttrium<br>89 | 40<br>Zr<br>zirconium<br>91 | 41<br>Nb<br>niobium<br>93 | 42<br>Mo<br>molybdenum<br>96 | 43<br>Tc<br>technetium<br>– | 44<br>Ru<br>ruthenium<br>101 | 45<br>Rh<br>rhodium<br>103 | 46<br>Pd<br>palladium<br>106 | 47<br>Ag<br>silver<br>108 | 48<br>Cd<br>cadmium<br>112 | 49<br>In<br>indium<br>115 | 50<br>Sn<br>tin<br>119 | 51<br>Sb<br>antimony<br>122 | 52<br>Te<br>tellurium<br>128 | 53<br>I<br>iodine<br>127 | 54<br>Xe<br>xenon<br>131 |
| | 55<br>Cs<br>caesium<br>133 | 56<br>Ba<br>barium<br>137 | 57–71<br>lanthanoids | 72<br>Hf<br>hafnium<br>178 | 73<br>Ta<br>tantalum<br>181 | 74<br>W<br>tungsten<br>184 | 75<br>Re<br>rhenium<br>186 | 76<br>Os<br>osmium<br>190 | 77<br>Ir<br>iridium<br>192 | 78<br>Pt<br>platinum<br>195 | 79<br>Au<br>gold<br>197 | 80<br>Hg<br>mercury<br>201 | 81<br>Tl<br>thallium<br>204 | 82<br>Pb<br>lead<br>207 | 83<br>Bi<br>bismuth<br>209 | 84<br>Po<br>polonium<br>– | 85<br>At<br>astatine<br>– | 86<br>Rn<br>radon<br>– |
| | 87<br>Fr<br>francium<br>– | 88<br>Ra<br>radium<br>– | 89–103<br>actinoids | 104<br>Rf<br>rutherfordium<br>– | 105<br>Db<br>dubnium<br>– | 106<br>Sg<br>seaborgium<br>– | 107<br>Bh<br>bohrium<br>– | 108<br>Hs<br>hassium<br>– | 109<br>Mt<br>meitnerium<br>– | 110<br>Ds<br>darmstadtium<br>– | 111<br>Rg<br>roentgenium<br>– | 112<br>Cn<br>copernicium<br>– | | 114<br>Fl<br>flerovium<br>– | | 116<br>Lv<br>livermorium<br>– | | |

| | | | | | | | | | | | | | | | |
|---|---|---|---|---|---|---|---|---|---|---|---|---|---|---|---|
| lanthanoids | 57<br>La<br>lanthanum<br>139 | 58<br>Ce<br>cerium<br>140 | 59<br>Pr<br>praseodymium<br>141 | 60<br>Nd<br>neodymium<br>144 | 61<br>Pm<br>promethium<br>– | 62<br>Sm<br>samarium<br>150 | 63<br>Eu<br>europium<br>152 | 64<br>Gd<br>gadolinium<br>157 | 65<br>Tb<br>terbium<br>159 | 66<br>Dy<br>dysprosium<br>163 | 67<br>Ho<br>holmium<br>165 | 68<br>Er<br>erbium<br>167 | 69<br>Tm<br>thulium<br>169 | 70<br>Yb<br>ytterbium<br>173 | 71<br>Lu<br>lutetium<br>175 |
| actinoids | 89<br>Ac<br>actinium<br>– | 90<br>Th<br>thorium<br>232 | 91<br>Pa<br>protactinium<br>231 | 92<br>U<br>uranium<br>238 | 93<br>Np<br>neptunium<br>– | 94<br>Pu<br>plutonium<br>– | 95<br>Am<br>americium<br>– | 96<br>Cm<br>curium<br>– | 97<br>Bk<br>berkelium<br>– | 98<br>Cf<br>californium<br>– | 99<br>Es<br>einsteinium<br>– | 100<br>Fm<br>fermium<br>– | 101<br>Md<br>mendelevium<br>– | 102<br>No<br>nobelium<br>– | 103<br>Lr<br>lawrencium<br>– |

The volume of one mole of any gas is 24 $dm^3$ at room temperature and pressure (r.t.p.).

© UCLES 2021