Cambridge Assessment International Education

Cambridge IGCSE™

COMBINED SCIENCE **0653/22**

Paper 2 Multiple Choice (Extended) **February/March 2022**

45 minutes

You must answer on the multiple choice answer sheet.

You will need: Multiple choice answer sheet
Soft clean eraser
Soft pencil (type B or HB is recommended)

INSTRUCTIONS

- There are **forty** questions on this paper. Answer **all** questions.
- For each question there are four possible answers **A**, **B**, **C** and **D**. Choose the **one** you consider correct and record your choice in soft pencil on the multiple choice answer sheet.
- Follow the instructions on the multiple choice answer sheet.
- Write in soft pencil.
- Write your name, centre number and candidate number on the multiple choice answer sheet in the spaces provided unless this has been done for you.
- Do **not** use correction fluid.
- Do **not** write on any bar codes.
- You may use a calculator.

INFORMATION

- The total mark for this paper is 40.
- Each correct answer will score one mark.
- Any rough working should be done on this question paper.
- The Periodic Table is printed in the question paper.

This document has **16** pages.

IB22 03_0653_22/3RP
© UCLES 2022

1 What is the function of the cell membrane?

A to control which substances move in and out of the cell

B to hold the DNA of the cell

C to hold the chlorophyll of the cell

D to store nutrients or waste products

2

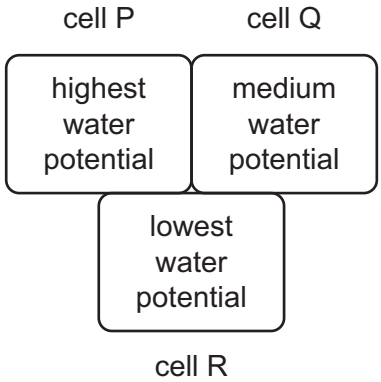

The diagram shows three plant cells, P, Q and R.

What is the correct net movement of water by osmosis?

A

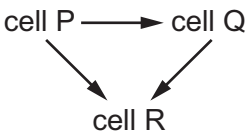

B

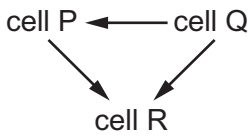

C

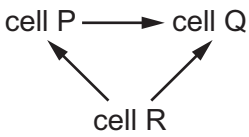

D

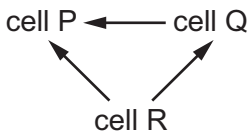

3

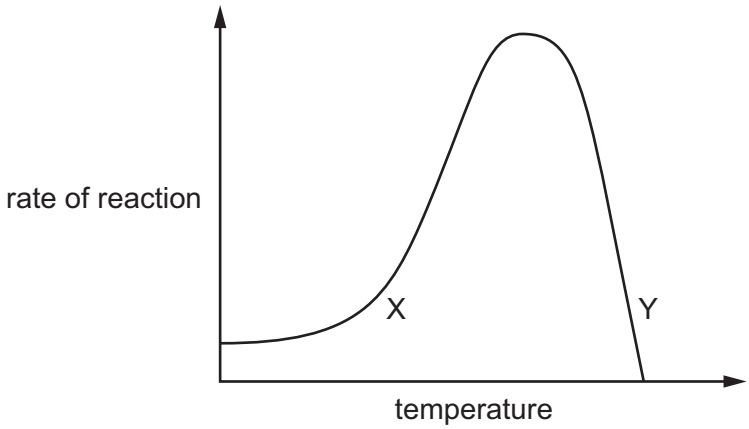

The graph shows the rate of an enzyme-controlled reaction at different temperatures.

Which row is correct at point X?

	kinetic energy of substrate	enzyme denatured
A	higher than at Y	no
B	higher than at Y	yes
C	lower than at Y	no
D	lower than at Y	yes

4

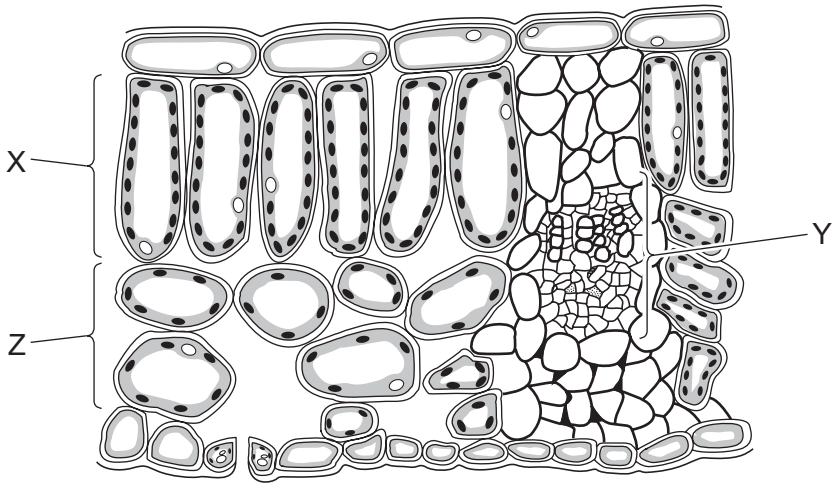

The diagram shows a section through a leaf.

Which row correctly identifies the labelled parts of the leaf section?

	X	Y	Z
A	cuticle	vascular bundle	palisade mesophyll
B	palisade mesophyll	vascular bundle	spongy mesophyll
C	palisade mesophyll	cuticle	spongy mesophyll
D	spongy mesophyll	cuticle	vascular bundle

5 Which row is correct for chemical digestion?

	food	enzyme	substances produced
A	fat	protease	fatty acids and glycerol
B	fat	lipase	amino acids
C	protein	lipase	fatty acids and glycerol
D	protein	protease	amino acids

6

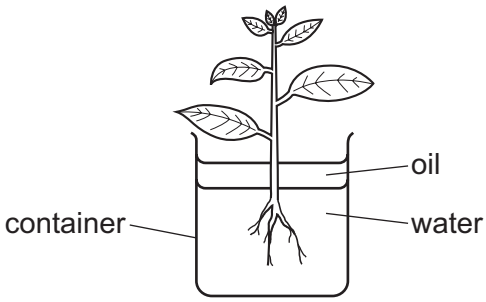

The diagram shows a plant in a container of water. The layer of oil stops the water in the container from evaporating.

The initial mass of the container and its contents is 296 g.

After two hours, the mass of the container and its contents is 292 g.

What is the rate of transpiration in this time?

A 148 g of water per hour

B 146 g of water per hour

C 4 g of water per hour

D 2 g of water per hour

7

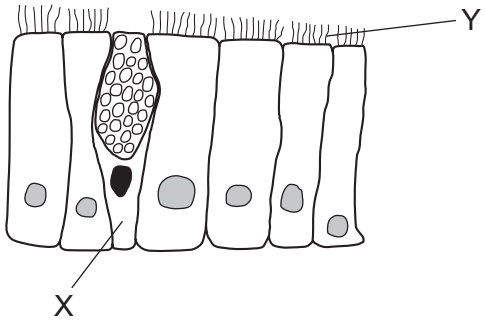

The diagram shows two different types of cell which line the trachea in the gas exchange system.

Which row describes the roles of X and Y?

	X	Y
A	produces mucus	traps pathogens
B	produces mucus	moves pathogens towards the mouth
C	moves pathogens towards the mouth	traps pathogens
D	moves pathogens towards the mouth	moves pathogens towards the mouth

8 In the equation for respiration shown, the components have been represented by numbers.

$$1 + 2 \rightarrow 3 + 4$$

Each component has been given a letter, as shown.

W = carbon dioxide, X = glucose, Y = oxygen, Z = water

Which letter should be inserted into each position in the equation?

	1	2	3	4
A	W	Y	X	Z
B	W	Z	X	Y
C	X	Y	W	Z
D	X	Z	W	Y

9

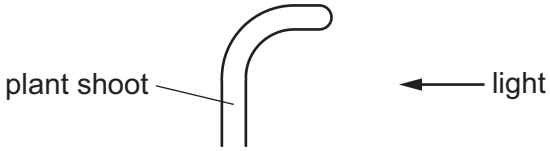

The shoot of a plant grows towards the light.

Which diagram shows the correct distribution of auxin in this shoot?

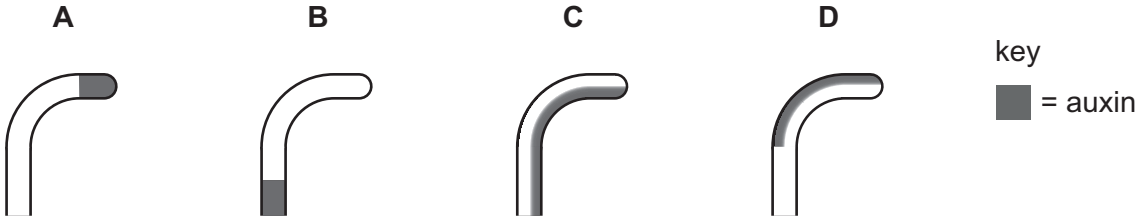

10 Which features are correct for a wind-pollinated flower?

	nectar	petals
A	absent	small
B	absent	large
C	present	small
D	present	large

11 During pregnancy, what protects the embryo against toxins?

A amniotic fluid

B amniotic sac

C placenta

D umbilical cord

12 A human eats vegetables.

Which row describes the position of the human in the food chain?

	consumer	trophic level
A	primary	first
B	primary	second
C	secondary	first
D	secondary	second

13

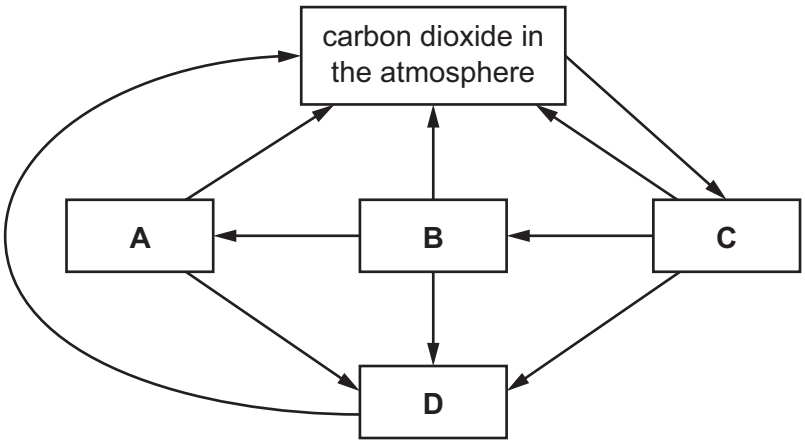

Which labelled box represents plants in the carbon cycle?

14

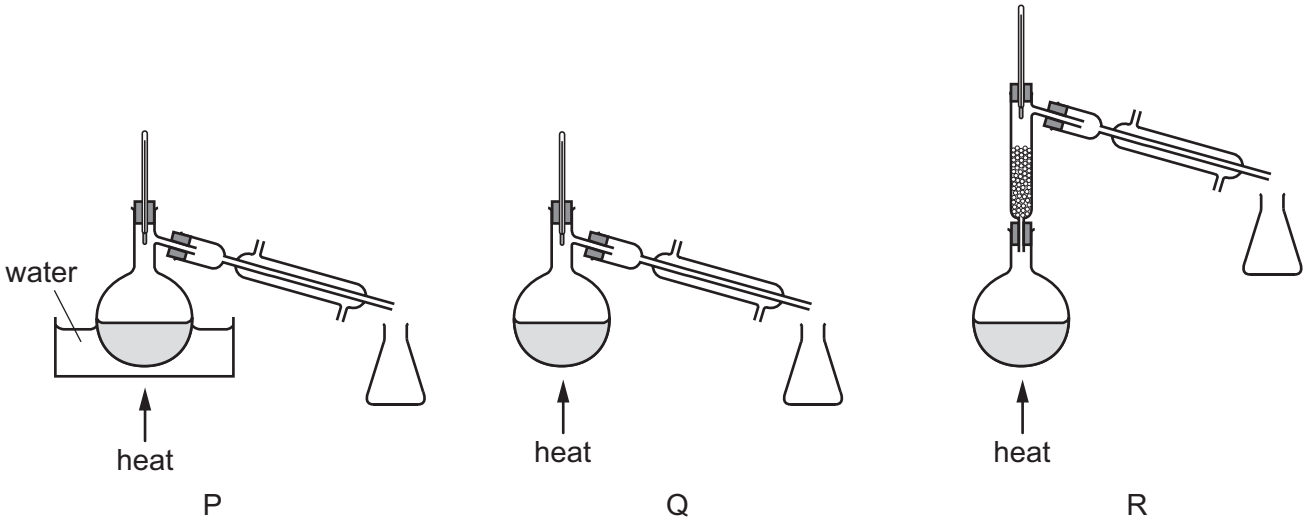

A mixture contains two liquids.

One liquid has a boiling point of 120 °C.

The other liquid has a boiling point of 160 °C.

They are separated by fractional distillation.

Which apparatus is used to separate the two liquids?

A P and Q **B** P only **C** Q only **D** R only

15 Iodine is a non-metal.

It is a solid at room temperature.

What is a property of iodine?

A It can be stretched into a wire.

B It is brittle.

C It is a good conductor of electricity.

D It is a good conductor of heat.

16 The atomic number of argon is 18.

The mass number of argon is 40.

How many protons, neutrons and electrons are in an argon atom?

	protons	neutrons	electrons
A	18	22	18
B	18	22	22
C	22	18	18
D	22	18	22

17 Which dot-and-cross diagram represents the bonding in nitrogen?

A

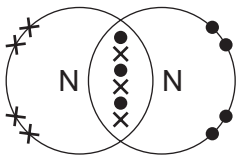

B

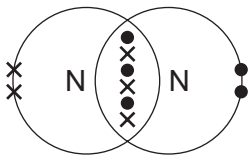

C

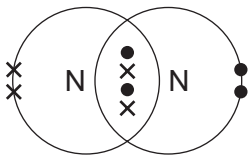

D

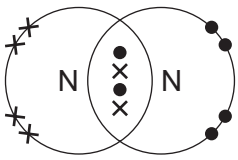

18 What happens at the anode during the electrolysis of molten aluminium oxide?

A Aluminium ions gain electrons to form aluminium atoms.

B Aluminium ions lose electrons to form aluminium atoms.

C Oxide ions gain electrons to form oxygen molecules.

D Oxide ions lose electrons to form oxygen molecules.

© UCLES 2022

19 Steam condenses to form liquid water.

Which row shows the type of reaction and the energy level diagram for this change?

	type of reaction	energy level diagram
A	endothermic	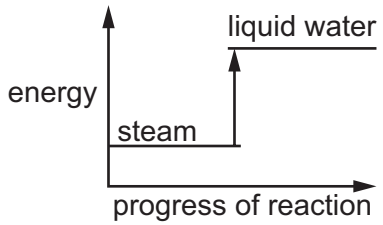
B	endothermic	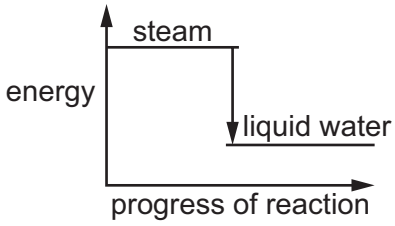
C	exothermic	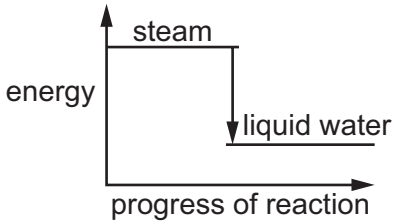
D	exothermic	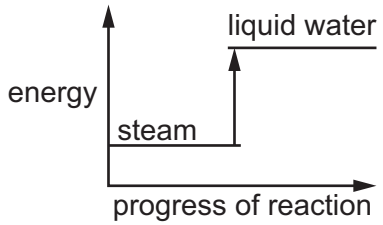

20 In which reaction is carbon dioxide **not** formed?

A adding hydrochloric acid to calcium

B adding hydrochloric acid to calcium carbonate

C burning coal in air

D burning methane in air

21 Which statements about elements in Group I of the Periodic Table are correct?

1 They become less reactive going down the group.

2 Sodium forms positive ions more easily than lithium.

3 Their melting points increase going down the group.

4 Rubidium is more dense than sodium.

A 1 and 2 **B** 1 and 3 **C** 2 and 4 **D** 3 and 4

22 Which statement about noble gases is correct?

A Argon is used in lamps because it gives out a bright light when it is heated.

B Helium is used to fill balloons because it is more dense than air.

C Krypton forms diatomic molecules because it is an unreactive gas.

D Neon is unreactive because it has a full outer shell of electrons.

23 X, Y and Z are three metals.

When Z is heated with the oxide of X, the metal X is formed.

When X is added to a solution of Y^{2+} ions, no reaction takes place.

What is the order of reactivity of the metals?

	least reactive →		most reactive
A	X	Y	Z
B	Y	X	Z
C	Y	Z	X
D	Z	Y	X

24 Which statement describes the correct order in which two reactions in a blast furnace occur?

A Carbon dioxide is reduced, then carbon monoxide is oxidised.

B Carbon monoxide is oxidised, then carbon dioxide is reduced.

C Carbon monoxide is reduced, then carbon is oxidised.

D Iron oxide is reduced, then carbon is oxidised.

25 Which statement about carbon dioxide is correct?

A Carbon dioxide is the only greenhouse gas.

B Carbon dioxide makes up approximately 4% of clean air.

C Increased concentrations of carbon dioxide enhance the greenhouse effect.

D The only source of carbon dioxide in the air is from motor vehicles.

26 Refinery gas contains methane.

Which statement about methane is correct?

A Its boiling point is high because it has strong forces of attraction between molecules.

B Its boiling point is high because it has weak forces of attraction between molecules.

C Its boiling point is low because it has strong forces of attraction between molecules.

D Its boiling point is low because it has weak forces of attraction between molecules.

27 Which description identifies the monomer that is used to form poly(ethene) by addition polymerisation?

A saturated alkane

B saturated alkene

C unsaturated alkane

D unsaturated alkene

28

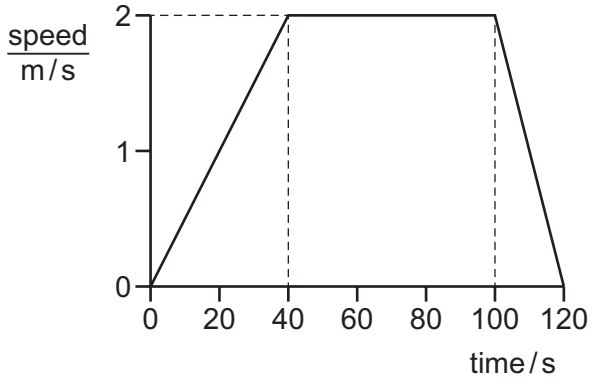

A boy walks for 120 s. The graph shows how the speed of the boy varies with time.

What is the distance travelled by the boy while his speed is increasing?

A 20 m **B** 40 m **C** 80 m **D** 120 m

29

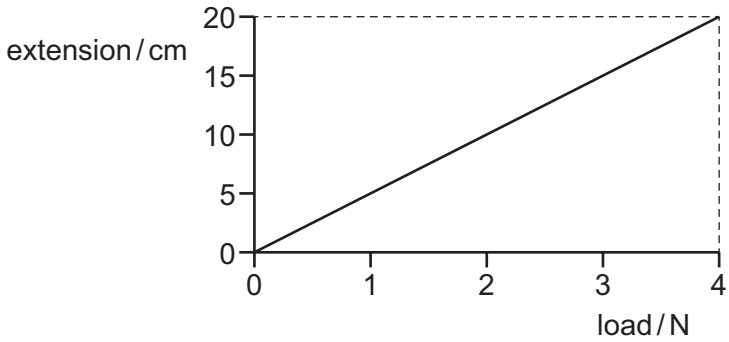

The diagram shows an extension–load graph for a spring.

What is the spring constant *k* of the spring?

A 0.20 N / cm **B** 5.0 N / cm **C** 40 N / cm **D** 80 N / cm

30

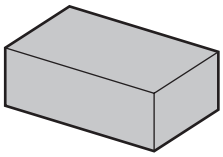

A brick of mass *m* has an area *A* in contact with the ground.

The gravitational force on unit mass is *g*.

Which expression gives the pressure on the ground due to the brick?

A mgA **B** $\frac{m}{Ag}$ **C** $\frac{Ag}{m}$ **D** $\frac{mg}{A}$

31 An object of mass *m* is travelling at speed *v* at a constant height *h* above the ground.

Which expressions give the kinetic energy and the gravitational potential energy of the object?

	kinetic energy	gravitational potential energy
A	$\frac{1}{2}mv^2$	$\frac{mg}{h}$
B	$\frac{1}{2}mv^2$	mgh
C	$\frac{1}{2}(mv)^2$	$\frac{mg}{h}$
D	$\frac{1}{2}(mv)^2$	mgh

32 A motor is used to lift a load of 3000 N through a vertical distance of 40 m in 2.0 minutes.

How much useful power does the motor produce?

A 1000 W **B** 9000 W **C** 60 000 W **D** 240 000 W

33 Electricity is generated in different power stations that use coal, hydroelectric dams, nuclear fission or geothermal resources.

How is a hydroelectric power station different from the other three types of power station?

A It is the only power station that uses steam as part of the process.

B It is the only power station that does not use steam as part of the process.

C It is the only power station that uses a renewable form of energy.

D It is the only power station that does not use a renewable form of energy.

34 A gas is trapped in a container.

Which properties of the molecules of the gas determine its temperature and its pressure?

	temperature determined by	pressure determined by
A	the separation of the molecules	how often the molecules collide with the container
B	the separation of the molecules	the forces between the molecules
C	the speed of the molecules	how often the molecules collide with the container
D	the speed of the molecules	the forces between the molecules

35

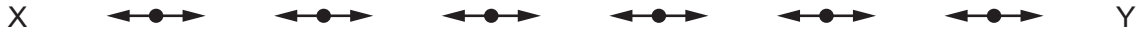

A wave travels through a substance from point X to point Y. The arrows show the direction in which particles of the substance vibrate.

Which row states the type of wave involved and gives an example of this type of wave?

	type of wave	example
A	longitudinal	radio
B	longitudinal	sound
C	transverse	radio
D	transverse	sound

36 What is **not** part of the electromagnetic spectrum?

A gamma-radiation

B microwaves

C sound waves

D X-rays

37

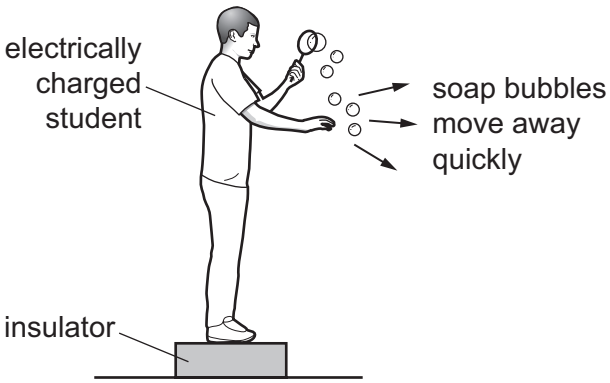

An electrically charged student produces soap bubbles. When he holds his hand near the bubbles, they move away quickly from his hand.

For this movement of the bubbles to happen, which statement is correct?

A The bubbles must be negatively charged.

B The bubbles must be positively charged.

C The bubbles must have the opposite charge to the charge on the student.

D The bubbles must have the same charge as the charge on the student.

38 Which two changes together must cause the resistance of a wire to increase?

	change in length of wire	change in cross-sectional area of wire
A	decrease	decrease
B	decrease	increase
C	increase	decrease
D	increase	increase

39

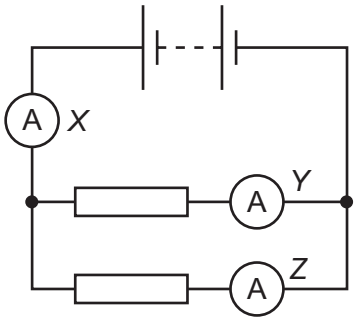

The diagram shows a circuit with three ammeters. The readings on the ammeters are *X*, *Y* and *Z*.

Which set of readings on the ammeters is possible?

	X / A	*Y* / A	*Z* / A
A	2	3	5
B	3	2	5
C	3	3	3
D	5	2	3

40 A worker uses an electric drill continuously for 1.0 hour.

The current in the drill is 5.0 A when connected to the 250 V mains.

How much electrical energy is transferred by the drill?

A 1.25 kJ **B** 180 kJ **C** 4500 kJ **D** 5400 kJ

Permission to reproduce items where third-party owned material protected by copyright is included has been sought and cleared where possible. Every reasonable effort has been made by the publisher (UCLES) to trace copyright holders, but if any items requiring clearance have unwittingly been included, the publisher will be pleased to make amends at the earliest possible opportunity.

To avoid the issue of disclosure of answer-related information to candidates, all copyright acknowledgements are reproduced online in the Cambridge Assessment International Education Copyright Acknowledgements Booklet. This is produced for each series of examinations and is freely available to download at www.cambridgeinternational.org after the live examination series.

Cambridge Assessment International Education is part of Cambridge Assessment. Cambridge Assessment is the brand name of the University of Cambridge Local Examinations Syndicate (UCLES), which is a department of the University of Cambridge.

© UCLES 2022

The Periodic Table of Elements

Key

atomic number
atomic symbol
name
relative atomic mass

Group	I	II											III	IV	V	VI	VII	VIII
								1 H hydrogen 1										2 He helium 4
	3 Li lithium 7	4 Be beryllium 9											5 B boron 11	6 C carbon 12	7 N nitrogen 14	8 O oxygen 16	9 F fluorine 19	10 Ne neon 20
	11 Na sodium 23	12 Mg magnesium 24											13 Al aluminium 27	14 Si silicon 28	15 P phosphorus 31	16 S sulfur 32	17 Cl chlorine 35.5	18 Ar argon 40
	19 K potassium 39	20 Ca calcium 40	21 Sc scandium 45	22 Ti titanium 48	23 V vanadium 51	24 Cr chromium 52	25 Mn manganese 55	26 Fe iron 56	27 Co cobalt 59	28 Ni nickel 59	29 Cu copper 64	30 Zn zinc 65	31 Ga gallium 70	32 Ge germanium 73	33 As arsenic 75	34 Se selenium 79	35 Br bromine 80	36 Kr krypton 84
	37 Rb rubidium 85	38 Sr strontium 88	39 Y yttrium 89	40 Zr zirconium 91	41 Nb niobium 93	42 Mo molybdenum 96	43 Tc technetium –	44 Ru ruthenium 101	45 Rh rhodium 103	46 Pd palladium 106	47 Ag silver 108	48 Cd cadmium 112	49 In indium 115	50 Sn tin 119	51 Sb antimony 122	52 Te tellurium 128	53 I iodine 127	54 Xe xenon 131
	55 Cs caesium 133	56 Ba barium 137	57–71 lanthanoids	72 Hf hafnium 178	73 Ta tantalum 181	74 W tungsten 184	75 Re rhenium 186	76 Os osmium 190	77 Ir iridium 192	78 Pt platinum 195	79 Au gold 197	80 Hg mercury 201	81 Tl thallium 204	82 Pb lead 207	83 Bi bismuth 209	84 Po polonium –	85 At astatine –	86 Rn radon –
	87 Fr francium –	88 Ra radium –	89–103 actinoids	104 Rf rutherfordium –	105 Db dubnium –	106 Sg seaborgium –	107 Bh bohrium –	108 Hs hassium –	109 Mt meitnerium –	110 Ds darmstadtium –	111 Rg roentgenium –	112 Cn copernicium –		114 Fl flerovium –		116 Lv livermorium –		

lanthanoids	57 La lanthanum 139	58 Ce cerium 140	59 Pr praseodymium 141	60 Nd neodymium 144	61 Pm promethium –	62 Sm samarium 150	63 Eu europium 152	64 Gd gadolinium 157	65 Tb terbium 159	66 Dy dysprosium 163	67 Ho holmium 165	68 Er erbium 167	69 Tm thulium 169	70 Yb ytterbium 173	71 Lu lutetium 175
actinoids	89 Ac actinium –	90 Th thorium 232	91 Pa protactinium 231	92 U uranium 238	93 Np neptunium –	94 Pu plutonium –	95 Am americium –	96 Cm curium –	97 Bk berkelium –	98 Cf californium –	99 Es einsteinium –	100 Fm fermium –	101 Md mendelevium –	102 No nobelium –	103 Lr lawrencium –

The volume of one mole of any gas is 24 dm^3 at room temperature and pressure (r.t.p.).

© UCLES 2022